INDIAN SCHOOL DARSAIT
TERM I-SEPTEMBER- 2019
SAMPLE PAPER
ENVIRONMENTAL STUDIES

Class: I Sec:_____ Date: _____

Name: …….. Roll No:……

I. Fill in the blanks with the words given below.

five , lungs , kennel , load

1. A dog lives in a _____.
2. I have _____ sense organs.
3. Donkeys carry _____ for us.
4. My _____ help me to breathe.

II. Choose the correct answer and fill in the blank.

1. A_____ is a living thing.

   a) book b) crow c) rock

2. _____ pumps blood to all parts of my body.

   a) kidney b) heart c) stomach

3. The_____ eats flesh of other animals.

   a) deer b) elephant c) lion

4. I smell a flower with my _____.

   a) eyes b) nose c) ears

III. State whether the following statements are true (T) or false (F)

1. A river is a man made thing. ☐
2. Cow gives us milk. ☐
3. A kidney is a sense organ. ☐
4. I see with my eyes. ☐

IV. Who am I ?

1. I am the king of the jungle.

   _____

2. I give you wool to make clothes.

   _____

3. I help you to draw , colour and write.

   _____

V. Circle the odd one.

1. river ,	table ,	ball ,	pencil.
2. eyes ,	skin ,	nose ,	hand.
3. lion ,	fox ,	tiger ,	bear.
4. stomach ,	lungs ,	neck ,	kidney.

VI. Match the following.

1. Horse a) 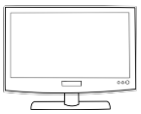

2. Rabbit b) 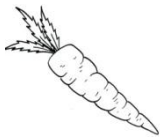

3. Eyes c) 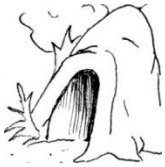

4. Lion d) 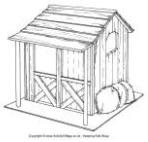

VII. Arrange the following animals in correct columns.

(Horse , Giraffe , Shark , Buffalo, Octopus , Cheetah)

Domestic animals	Wild animals	Aquatic animals

VIII. Answer the following.

1. Name any two herbivorous animals.

_____

2. Name any two body parts that are in pairs.

_____

IX. Draw and colour.

1. Living thing

2. Non living thing

3. Eyes

X.

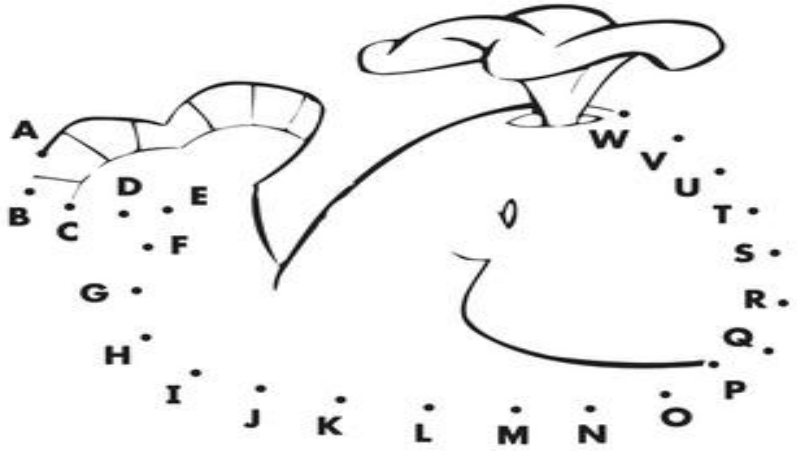

Join the dots and name the picture.

_____