# INDIAN SCHOOL DARSAIT

## HALF YEARLY EXAM, SEP 2019

## ENVIRONMENTAL SCIENCE

Class: I Sec: ___ Max.Marks: 25

Date: 22-09-2019 Time: 1hr

Name :_____ Roll No._____

**General Instructions:**

i. Read the question paper thoroughly and attempt your paper neatly.
ii. Marks are indicated against each question.
iii. All questions are compulsory.

Q. I Fill in the blanks with the words given below. 5 x ½ = 2½

| Stable | machine | eyes | wool | nose |
|---|---|---|---|---|

1. _____ help us to see things around us.
2. We get _____ from sheep and goat.
3. Our body works like a _____.
4. We smell with our _____.
5. We keep horse in a _____.

Q. II Choose the correct answer and fill in the blank. 5 x ½ = 2½

1. The monkeys live on _____.

a) den b) kennel c) trees d) web

2. A _____ is a man-made thing.

a) cow b) pen c) mountain d) fish

3. A pair of _____ cleans the blood.

a) kidneys b) eyes c) ears d) hands

4. A _____ is an omnivore.

a) lion b) goat c) fox d) crow

5. We taste with our _____

a) nose b) ears c) tongue d) skin

Q. III State whether the following statements are true (T) or false (F) 5 x ½ = 2½

1. We jump with the help of our hands. ☐
2. Tiger is a wild animal. ☐
3. Teeth help us in chewing the food. ☐
4. The horse and donkey carry loads for us. ☐
5. A pair of ears help us to smell. ☐

Q. IV Who am I ? 4X ½ = 2

1. I help to walk , dance and skip.

Ans: _____

2. I am the ship of the desert.

Ans: _____

3. I help to breathe.

Ans:_____

4. I live in a kennel.

Ans: _____

Q. V Circle the odd one. 4 X ½ = 2

1. sea, mountain, sunlight, table.
2. eyes, kidneys, lungs, heart .
3. cow, bear, sheep, pig.
4. hands, ears, nose, skin.

Q.VI Answer the following. 3 X 1 = 3

1. Name two carnivorous animals.

Ans: _____

2. Name the organ that pumps blood to all parts of the body.

Ans: _____

3. Name two animals that give us milk.

Ans: _____

Q.VII Arrange the following animals in correct columns. 6 x ½ = 3

| Rabbit, | Fox, | Bear, | Wolf, | Crow, | Deer, |
|---|---|---|---|---|---|

| Herbivores | Carnivores | Omnivores |
|---|---|---|
| | | |
| | | |

Q VIII Match the following. 5 x ½ = 2½

1. Hen

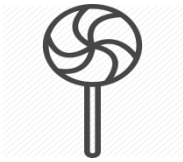

2. Ten

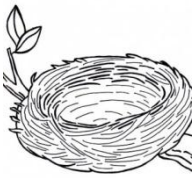

3.

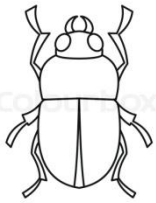

Bird

4.

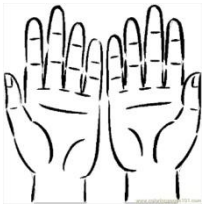

Insect

5.

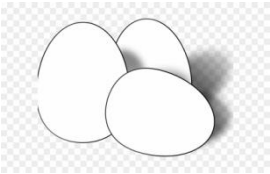

Tongue

Q.IX Draw and colour. 3 x 1 = 3

1. Man-made thing

2. Natural thing

3. Lips

Q. X

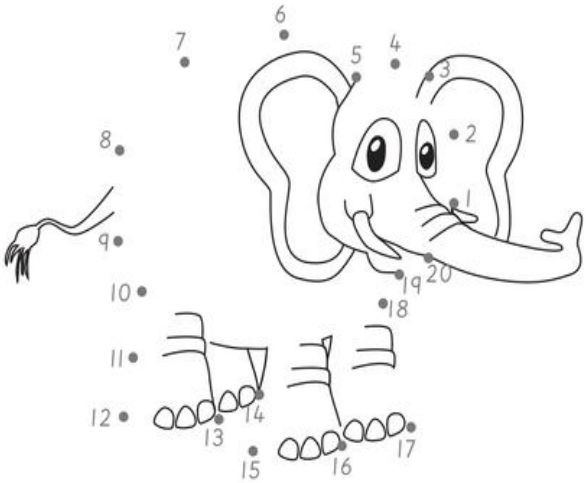

Join the dots and name the pictures. 2 X 1 = 2

_____