INDIAN SCHOOL DARSAIT
2018-19
Revision Worksheet – Mathematics
Subtraction up to 20

Name: ……. Date : ……

Class I & Sec: …….. Roll No : ……

Q I.

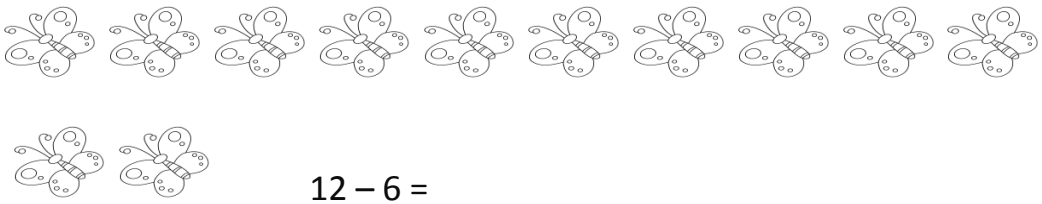

Subtract by crossing out.

12 – 6 = _____

Q II.

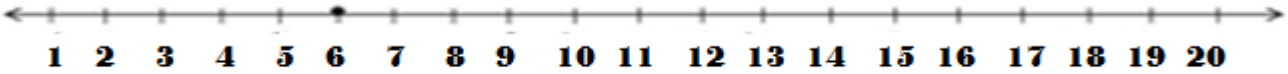

Subtract by counting backward on number line.

13 – 5 = _____

Q III.

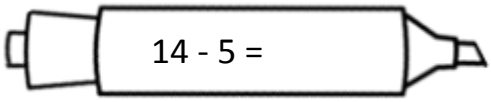

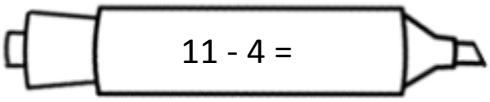

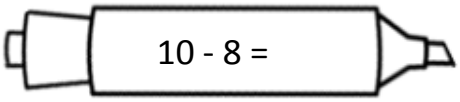

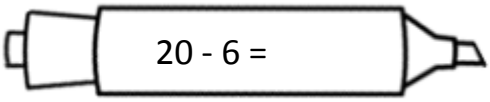

Subtract by counting backward.

Q IV. Subtract.

	T	O
	1	5
–		3

	T	O
	1	8
–		5

	T	O
	1	7
–		2

Q V. Solve the story sums.

Q1. There are 19 children in your class. 9 are boys. How many are girls in your class?

	T	O
–		

Ans: _____.

Q2. There are 16 birds on the branch of a tree. 4 flew away. How many birds are left on the branch of a tree?

	T	O
–		

Ans: _____.

Q3.Raju loves to share things. He has 15 chocolates. He gave away 2 chocolates. How many chocolates are left with him?

	T	O
–		

Ans: _____.

Q 4.There are 17 people in the lift. 6 people got out on first floor. How many people are remaining in the lift?

	T	O
–		

Ans._____.